Ćw. 1

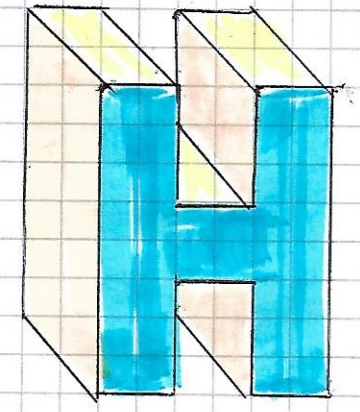

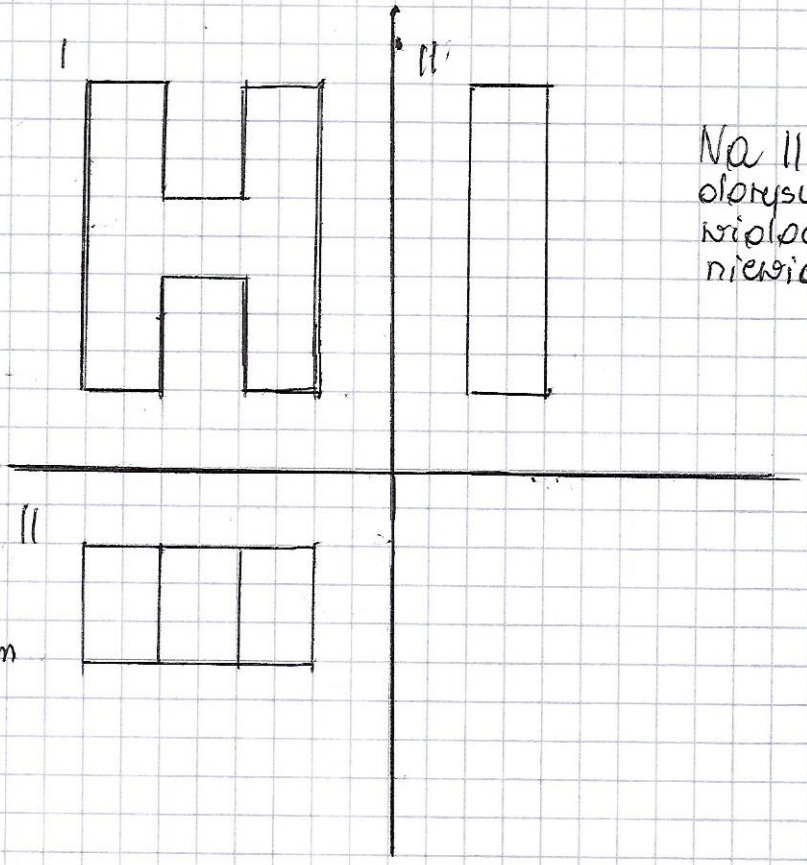

Na II rzutni dorysuj krawędzie widoczne lub niewidoczne

grubość figury = 15mm

Ćw. 2

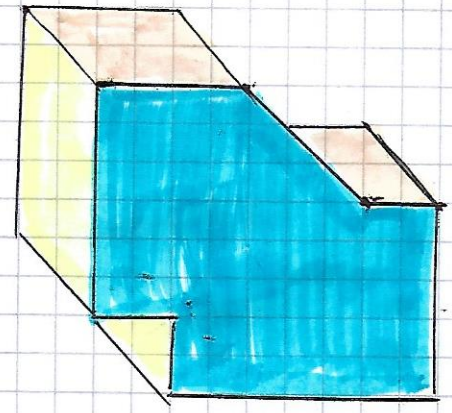

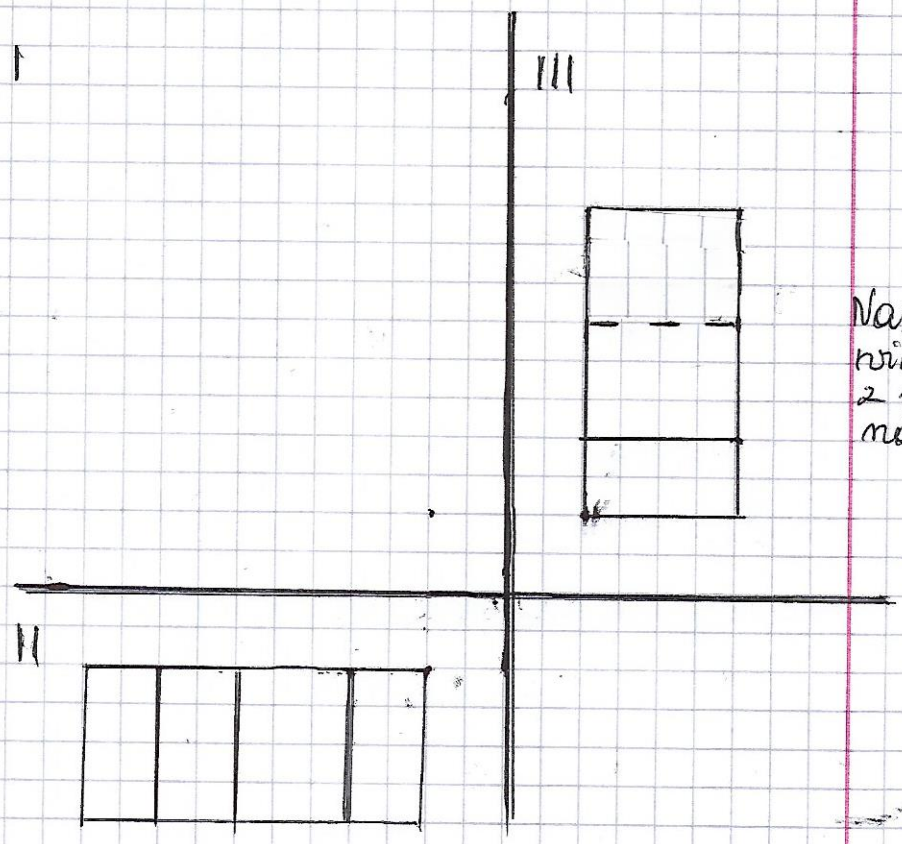

Narysuj widok z przodu na rzutni I

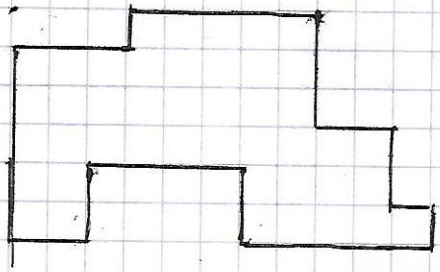

Praca domowa dla chętnych.

grubość figury = 15 mm